Cambridge International Examinations
Cambridge International General Certificate of Secondary Education

DESIGN AND TECHNOLOGY **0445/13**

Paper 1 Product Design **May/June 2015**

1 hour 15 minutes

Candidates answer on the pre-printed A3 Answer Sheets.

Additional Materials: Standard drawing equipment and coloured pencils.

READ THESE INSTRUCTIONS FIRST

Write your Centre number, candidate number and name in the spaces on **both** printed Answer Sheets.
Write in dark blue or black pen.
You may use an HB pencil for any diagrams, graphs or rough working.
Do not use staples, paper clips, glue or correction fluid.

Answer **one** question.
Write/draw your answers in the spaces provided on the Answer Sheets.
You may use a calculator.

At the end of the examination, fasten all your work securely together.
The number of marks is given in brackets [ ] at the end of each question or part question.
The total of the marks for this paper is 50.

This document consists of **4** printed A4 pages and **2** A3 Inserts.

DC (NH/FD) 111716/4 **R**
© UCLES 2015

CAMBRIDGE International Examinations

[Turn over

https://xtremepape.rs/

Answer **one** question only on the pre-printed A3 Answer Sheets provided.

1

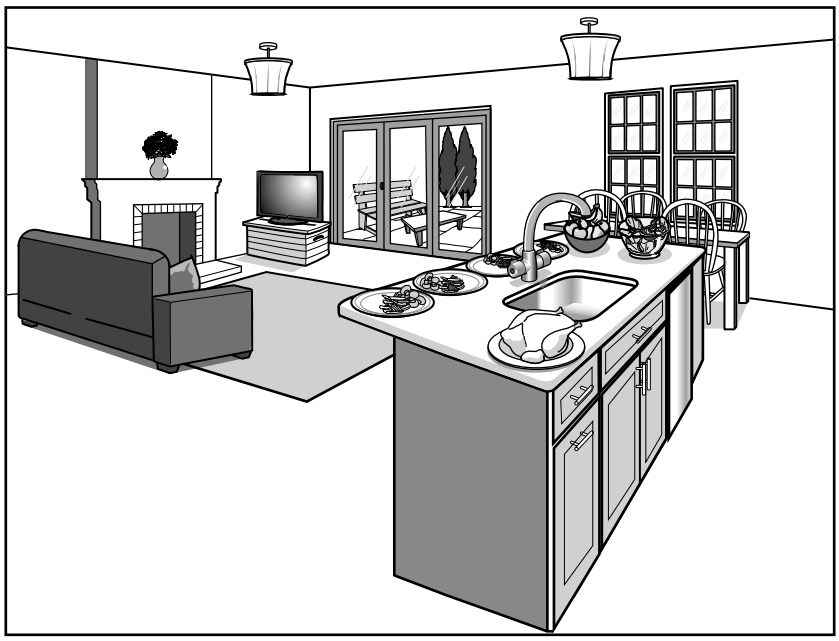

Food is often moved to the place where it is to be eaten.

Design a mobile unit which will allow six dishes of food to be moved at the same time.

(a) List **four** additional points about the function of such a mobile unit that you consider to be important. [4]

(b) Use sketches and notes to show **two** different methods which could be used to prevent food dishes from slipping off a flat surface. [4]

(c) Develop and sketch **three** ideas for the mobile unit. [12]

(d) Evaluate your ideas and justify why you have chosen **one** idea to develop more fully. [8]

(e) Draw, using a method of your own choice, a full solution to the problem. Include construction details and major dimensions. [12]

(f) Suggest **two** suitable specific materials for your solution and give reasons for your choice. [4]

(g) Outline a method used to manufacture **one** part of your solution. [6]

© UCLES 2015

https://xtremepape.rs/

2

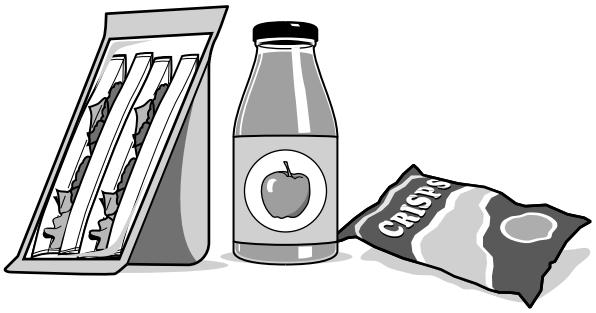

Shops selling snacks sometimes offer a discount if three items are purchased at the same time.

Design a point of sale carrier which holds three items and includes a logo for 'saver snacks offer'.

(a) List **four** additional points about the function of such a carrier that you consider to be important. [4]

(b) Use sketches and notes to show **two** different methods which could be used to provide a carrying handle for such a carrier. [4]

(c) Develop and sketch **three** ideas for the carrier. [12]

(d) Evaluate your ideas and justify why you have chosen **one** idea to develop more fully. [8]

(e) Draw, using a method of your own choice, a full solution to the problem. Include construction details and major dimensions. [12]

(f) Suggest **two** suitable specific materials for your solution and give reasons for your choice. [4]

(g) Outline a method used to manufacture **one** part of your solution. [6]

https://xtremepape.rs/

3

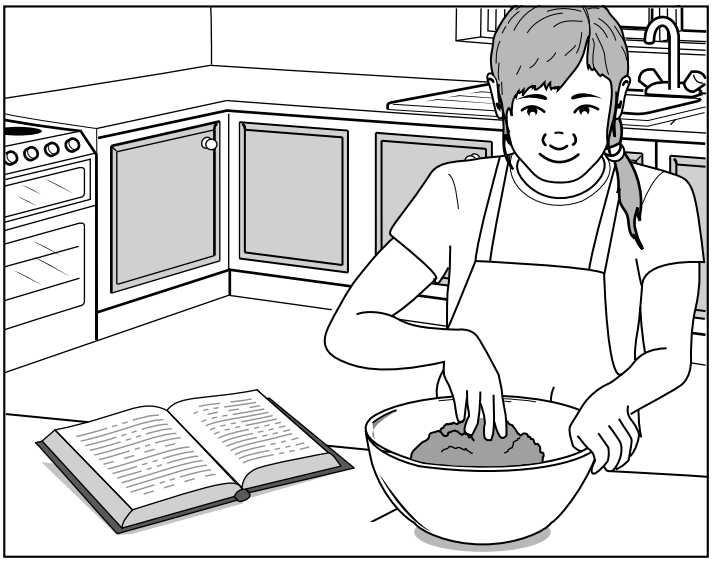

Recipe books are often used during food preparation.

Design a device which will allow the user to turn over a page of a recipe book without touching the book directly.

(a) List **four** additional points about the function of such a device that you consider to be important. [4]

(b) Use sketches and notes to show **two** different methods by which a recipe book could be protected when used during food preparation. [4]

(c) Develop and sketch **three** ideas for the device. [12]

(d) Evaluate your ideas and justify why you have chosen **one** idea to develop more fully. [8]

(e) Draw, using a method of your own choice, a full solution to the problem. Include construction details and major dimensions. [12]

(f) Suggest **two** suitable specific materials for your solution and give reasons for your choice. [4]

(g) Outline a method used to manufacture **one** part of your solution. [6]

Permission to reproduce items where third-party owned material protected by copyright is included has been sought and cleared where possible. Every reasonable effort has been made by the publisher (UCLES) to trace copyright holders, but if any items requiring clearance have unwittingly been included, the publisher will be pleased to make amends at the earliest possible opportunity.

To avoid the issue of disclosure of answer-related information to candidates, all copyright acknowledgements are reproduced online in the Cambridge International Examinations Copyright Acknowledgements Booklet. This is produced for each series of examinations and is freely available to download at www.cie.org.uk after the live examination series.

Cambridge International Examinations is part of the Cambridge Assessment Group. Cambridge Assessment is the brand name of University of Cambridge Local Examinations Syndicate (UCLES), which is itself a department of the University of Cambridge.

© UCLES 2015

https://xtremepape.rs/